Name _____ Date _____

Equal groups - Multiplication sentences

Which multiplication expression describes the model?

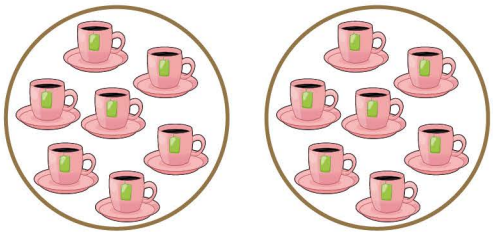

6 x 3 ☐ 2 x 7 ☑ 3 x 4 ☐

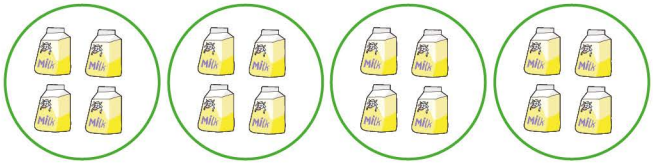

4 x 5 ☐ 4 x 4 ☐ 5 x 5 ☐

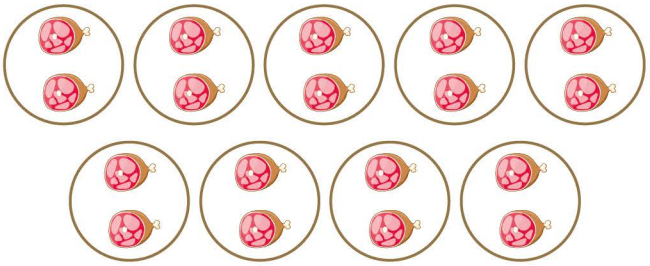

9 x 2 ☐ 8 x 4 ☐ 10 x 2 ☐

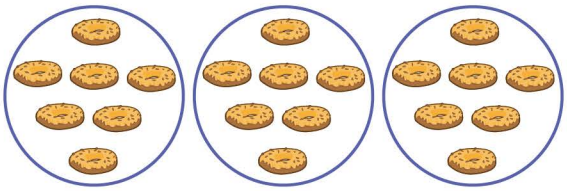

7 x 2 ☐ 3 x 5 ☐ 3 x 7 ☐

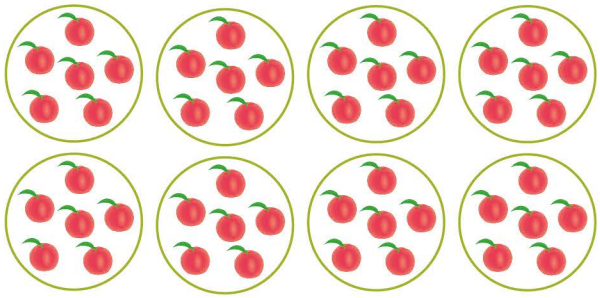

8 x 6 ☐ 9 x 8 ☐ 6 x 9 ☐

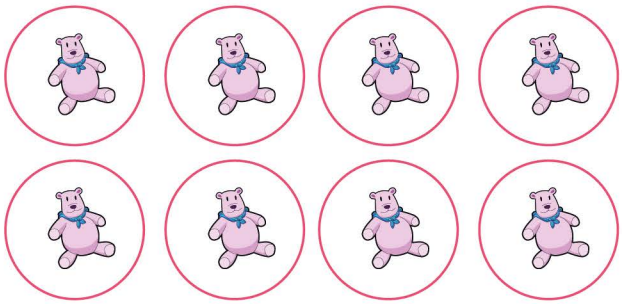

7 x 8 ☐ 8 x 1 ☐ 6 x 6 ☐

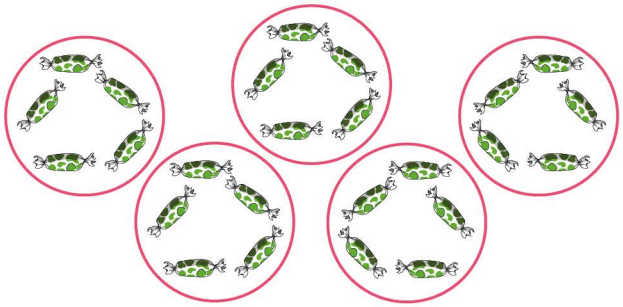

6 x 5 ☐ 6 x 3 ☐ 5 x 5 ☐

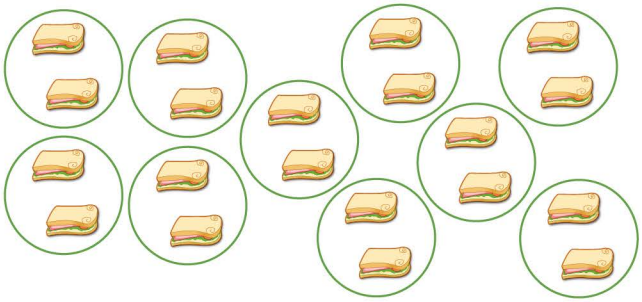

10 x 2 ☐ 2 x 9 ☐ 10 x 7 ☐

http://www.top1multiplicationquiz.com