Name _____ Date _____

# Count equal groups

Fill in the blank to describe the model.

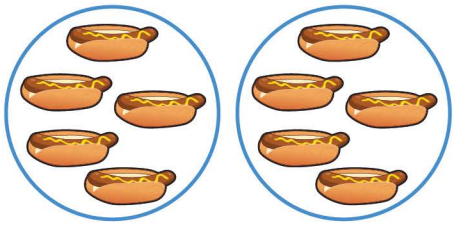

2 groups of 5

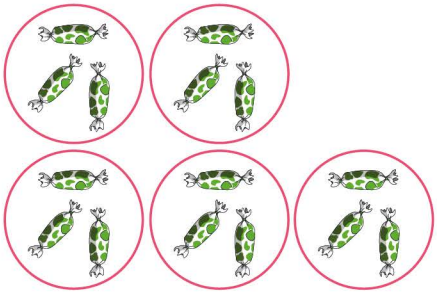

_____ groups of _____

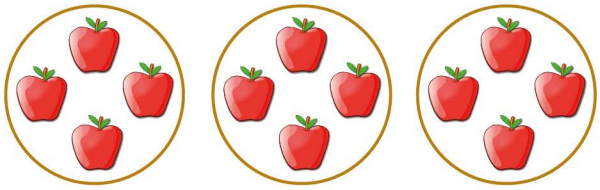

_____ groups of _____

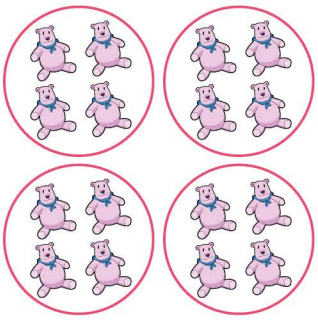

_____ groups of _____

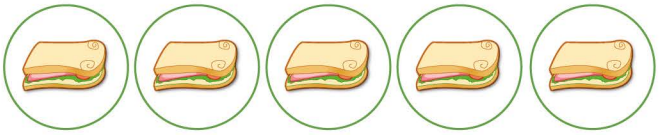

_____ groups of _____

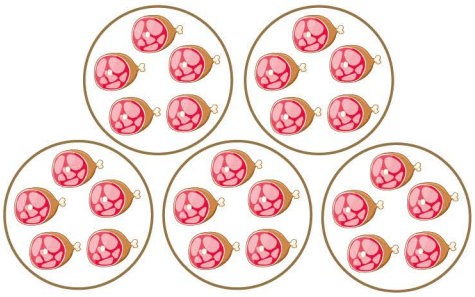

_____ groups of _____

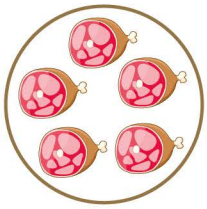

_____ group of _____

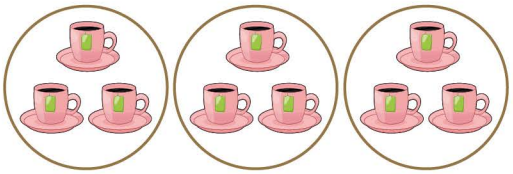

_____ groups of _____

http://www.top1multiplicationquiz.com