Name _____ Date _____

Arrays - Identify multiplication sentences

Which multiplication expression describes the model?

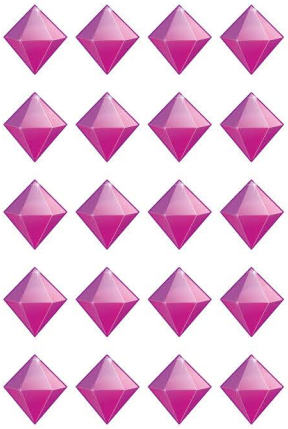

5 x 5 ☐ 5 x 8 ☐ 5 x 4 ☐

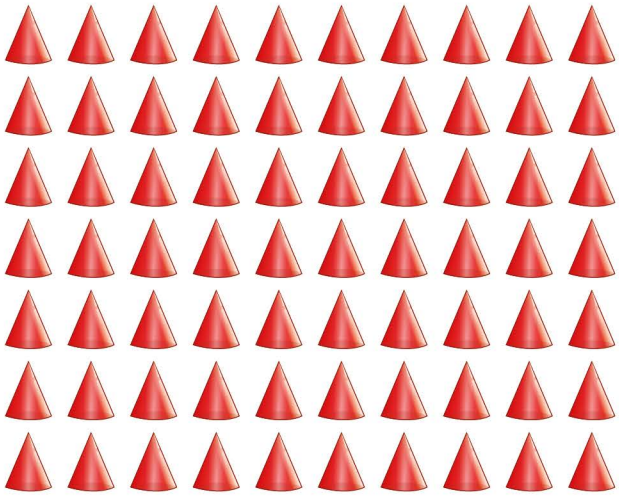

7 x 10 ☐ 9 x 6 ☐ 8 x 5 ☐

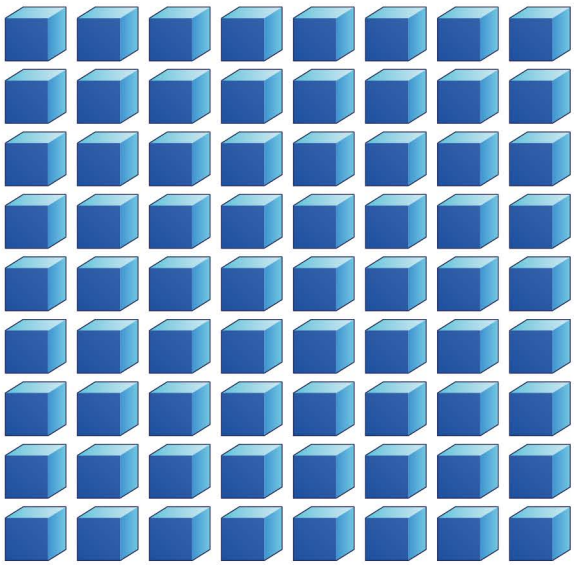

10 x 9 ☐ 9 x 8 ☐ 7 x 10 ☐

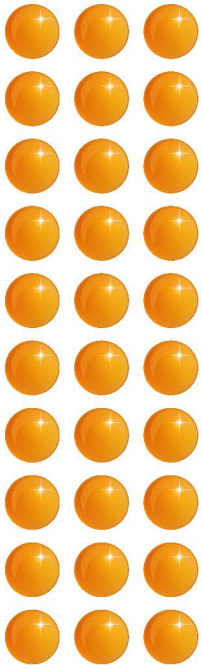

3 x 6 ☐ 4 x 4 ☐ 3 x 2 ☐

http://www.top1multiplicationquiz.com