Name: _____ Date: _____

Count equal groups

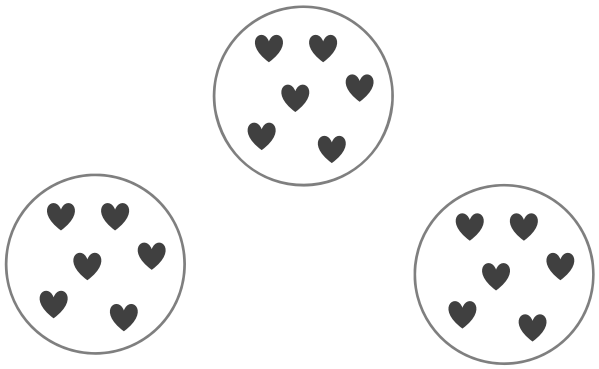

Fill in the blank to describe the model.

There are _____ groups of hearts.

There are _____ hearts in each group.

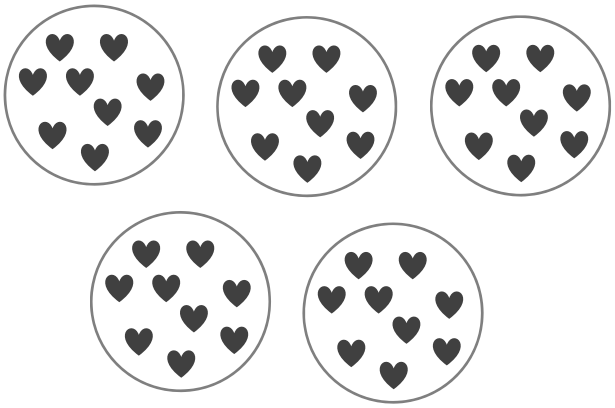

There are _____ groups of hearts.

There are _____ hearts in each group.

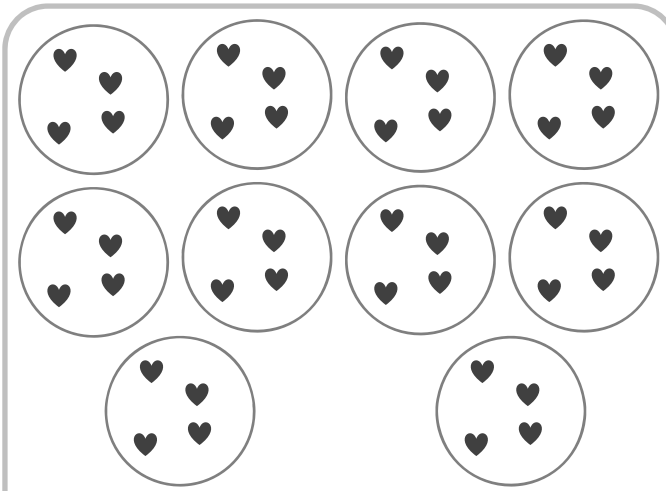

There are _____ groups of hearts.

There are _____ hearts in each group.

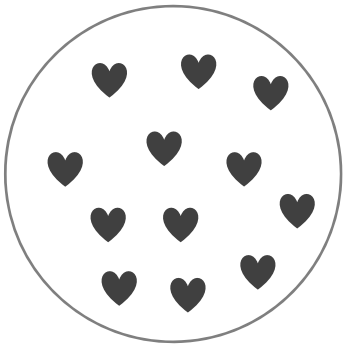

There is _____ group of hearts.

There are _____ hearts in the group.

© www.top1multiplicationquiz.com - 2016