Name: _____ Date: _____

Write multiplication sentences for equal groups

Complete the multiplication sentence that describes the model.

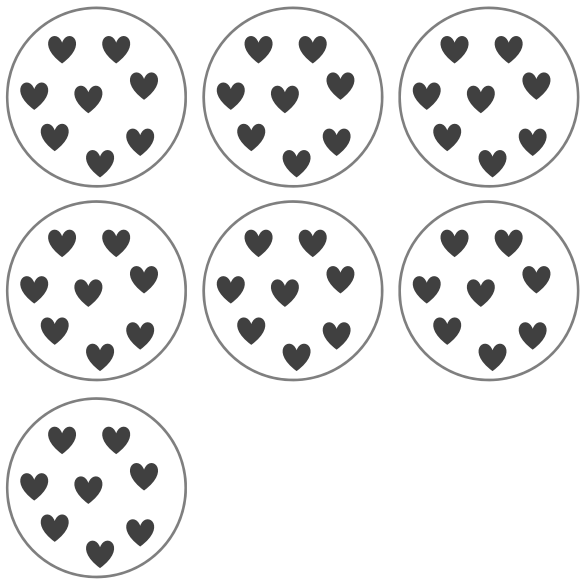

7 x _____ = 56

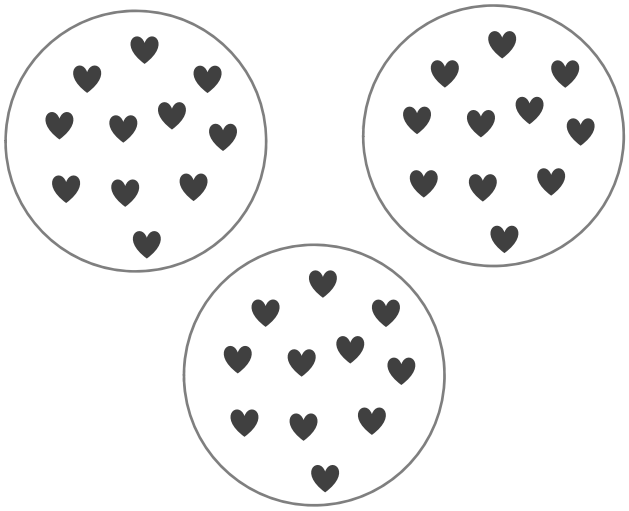

3 x _____ = 33

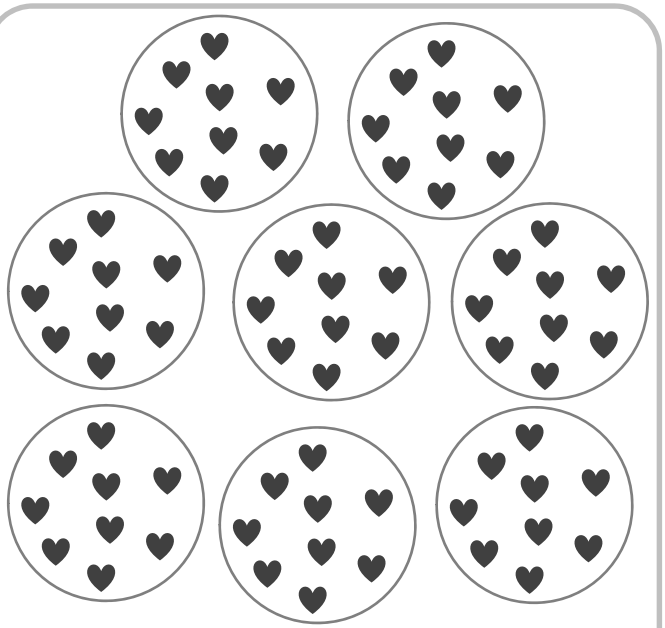

_____ x 9 = 72

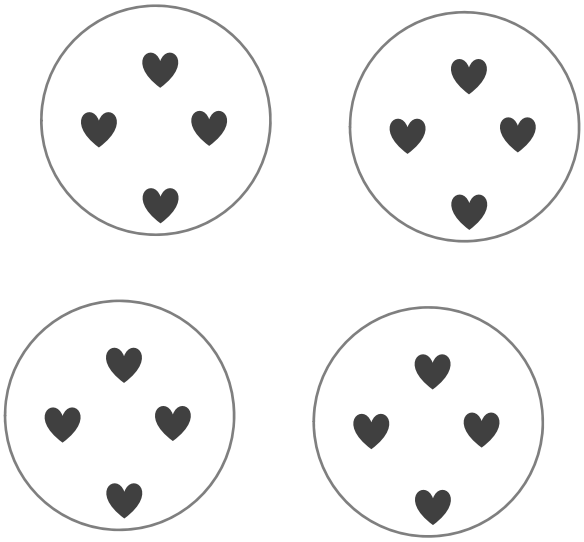

_____ x 4 = 16

© www.top1multiplicationquiz.com - 2016